Name: _____ Class: _____

Mini Kangaroo Competition 2021
I-Kids

Mark the correct answers with a cross

A-1

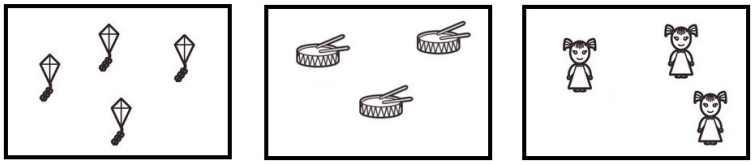

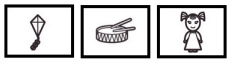

Which object appears 4 times?

A-2

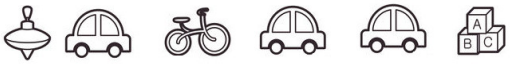

How many cars are there?

1	3	6

B-1

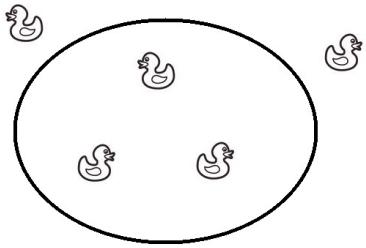

How many ducks are in the pond?

2	5	3

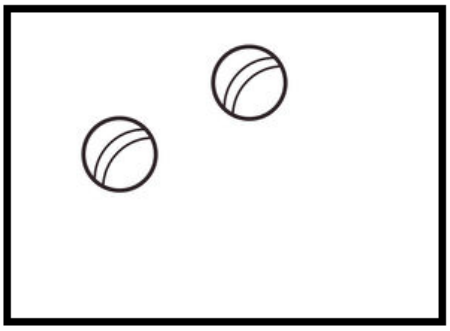

B-2

Add 2 balls to the box.

How many balls are there now?

6	2	4

C-1

1 2 3 4 ☐ 6

Which number is missing?

5	3	4

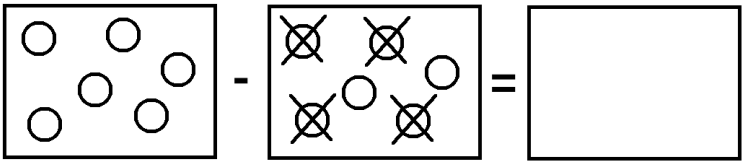

C-2

Draw, write and calculate.

☐ - **4** = ☐

How many circles are left?

2	4	6